Unit 14: Lesson 3 **Name**_____

Guided Learning Tasks 1 and 2 (estimate and measure the mass of each object).

	Estimate	Measure
Object A		
Object B		
Object C		
Object D		
Object E		

smallest mass **greatest mass**

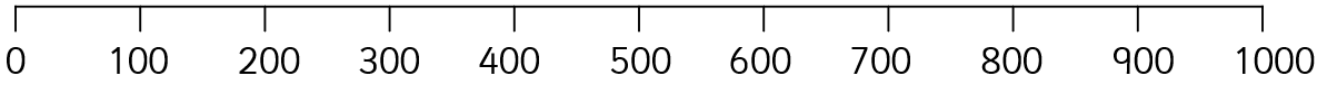

Write your estimates for the objects in the correct place on this number line.

smallest mass **greatest mass**

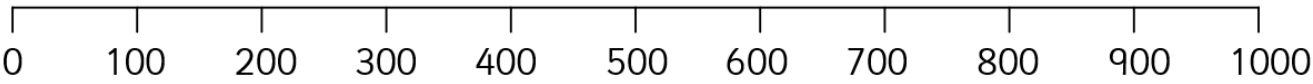

Write your measures for the objects in the correct place on this number line.

© Red Rose Mastery Maths Scheme: Year 3 (2020)

Independent Learning Tasks

	Estimate	Measure	Difference
Object A			
Object B			
Object C			
Object D			
Object E			

You can use the space below for your working out.

© Red Rose Mastery Maths Scheme: Year 3 (2020)